BROOKLINE
MUSIC
SCHOOL
EST 1924

BMS Music Theory Worksheet

Your Name: _____

1.

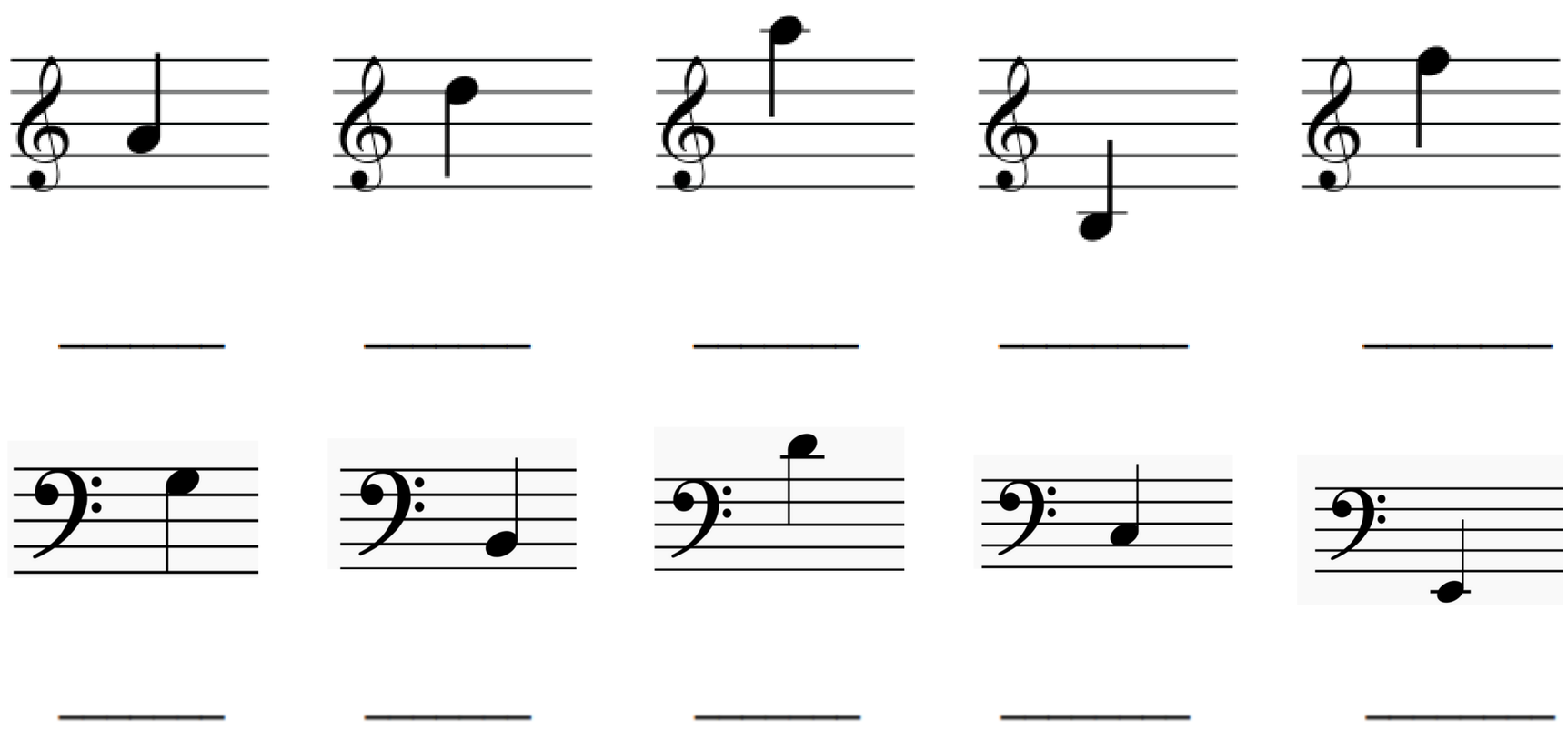

Write the names of the notes on the line below each:

2.

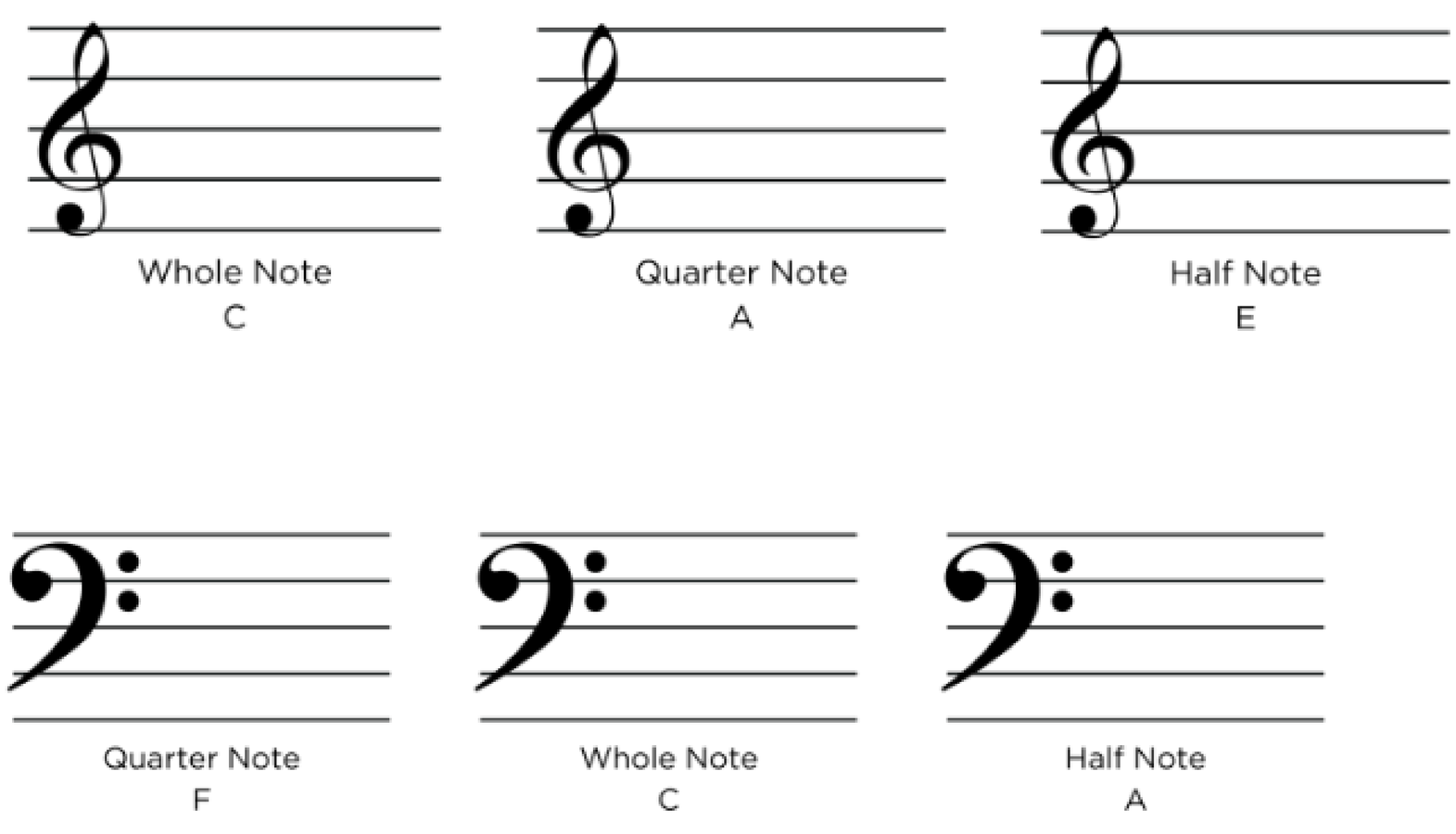

Write the following notes on the staff in the requested note value:

3.

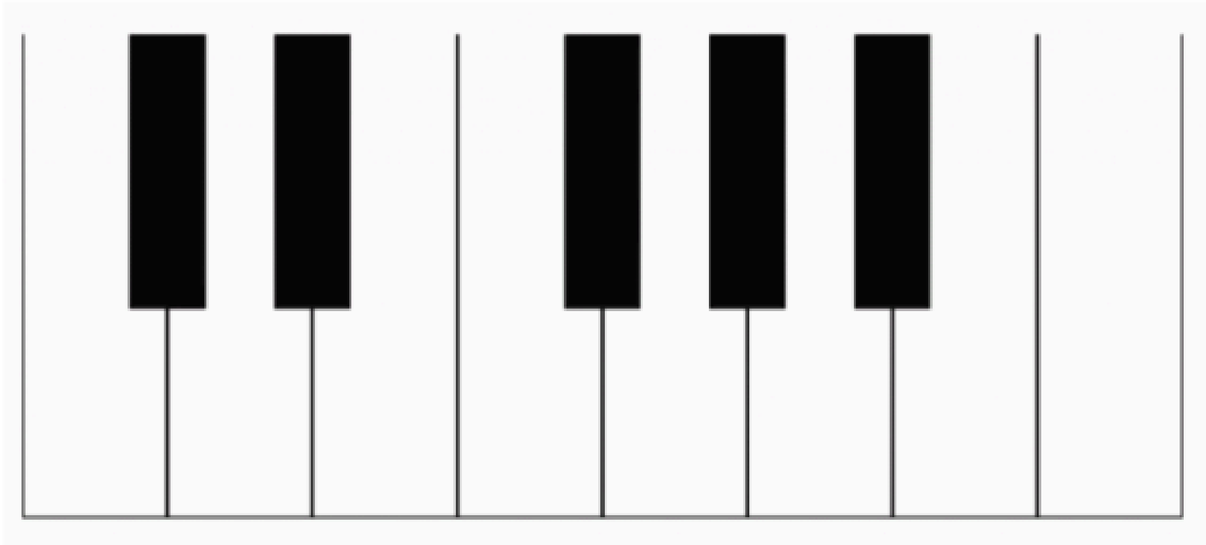

Please label all the keys on this keyboard:

4.

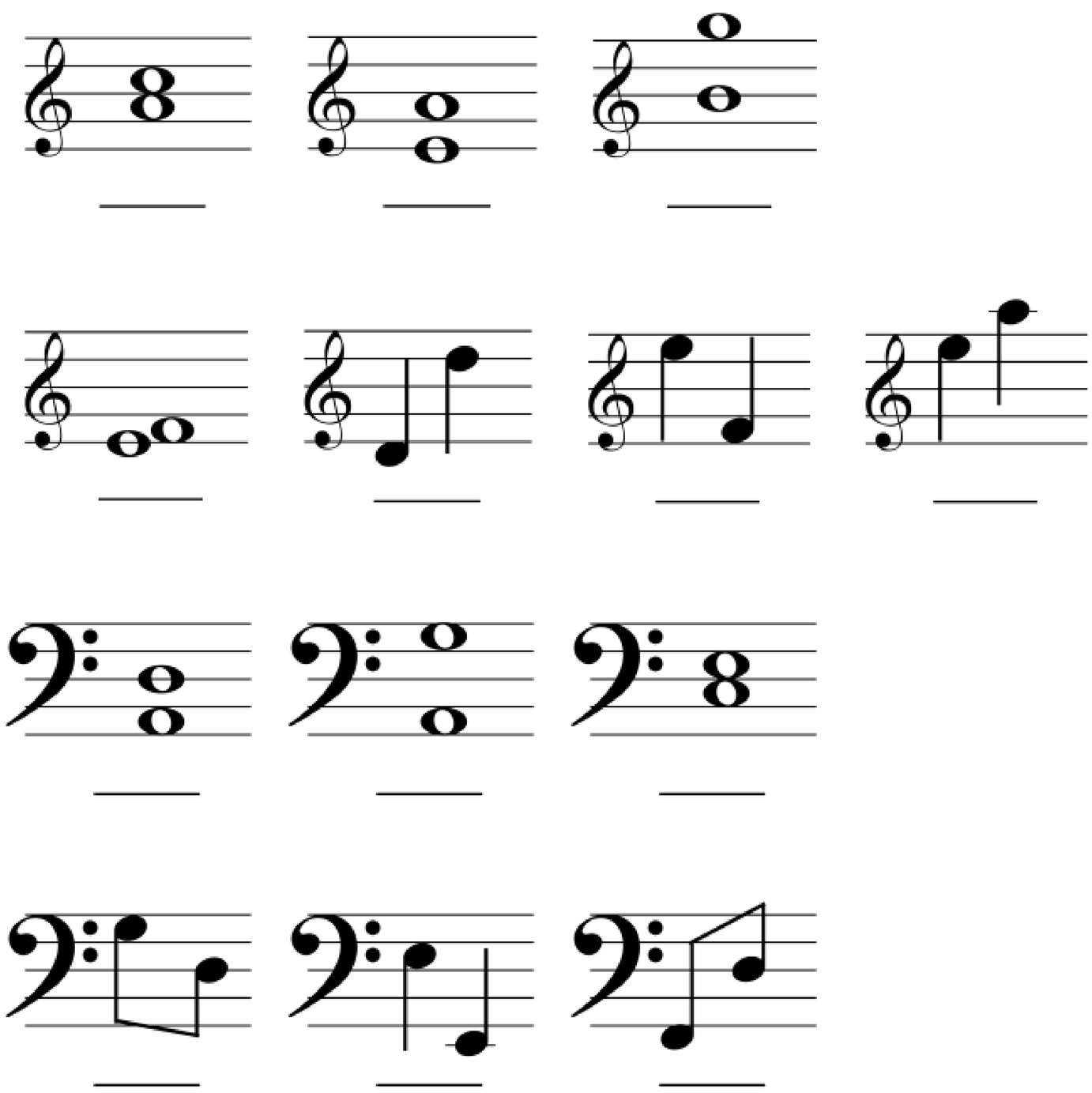

Please identify the following intervals on the line under each (e.g. “2nd”, “4th”, etc.):

5. Please write the following intervals above or below the note provided:

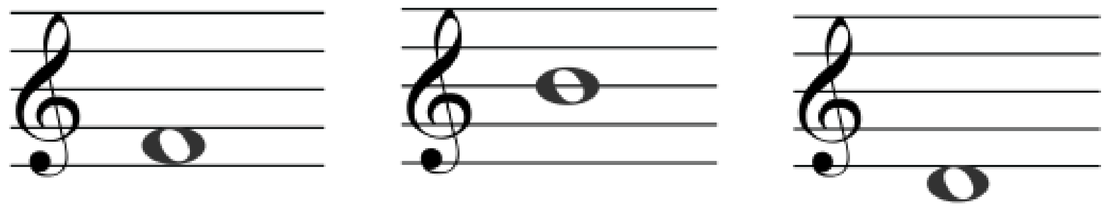

4th above 5th below octave above

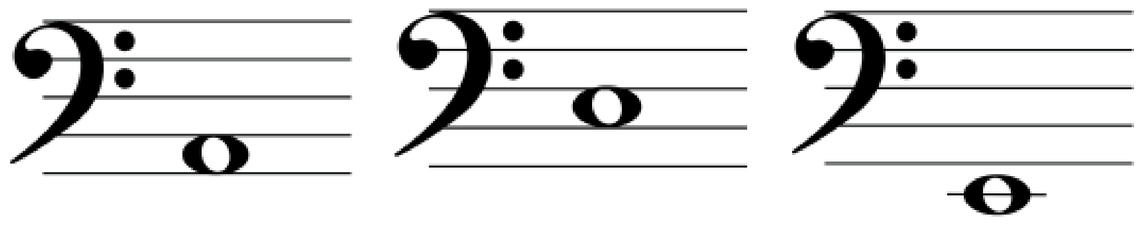

6th above 5th below 4th above

6.

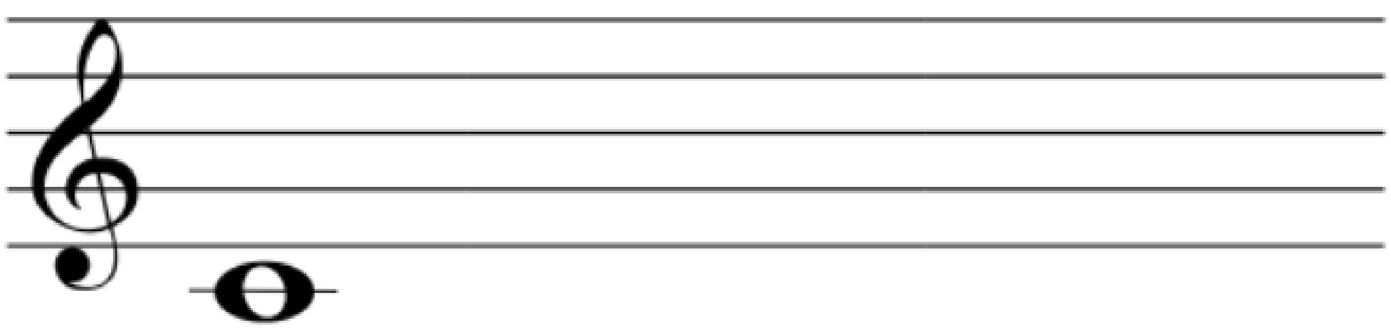

Please write a major scale beginning on C and circle where the **half steps** are:

7.

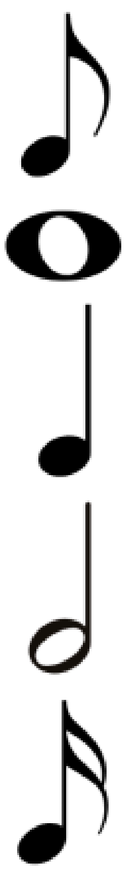

Draw lines matching the notes pictured with the correct name:

Whole Note

Sixteenth Note

Quarter Note

Eighth Note

Half Note

8.

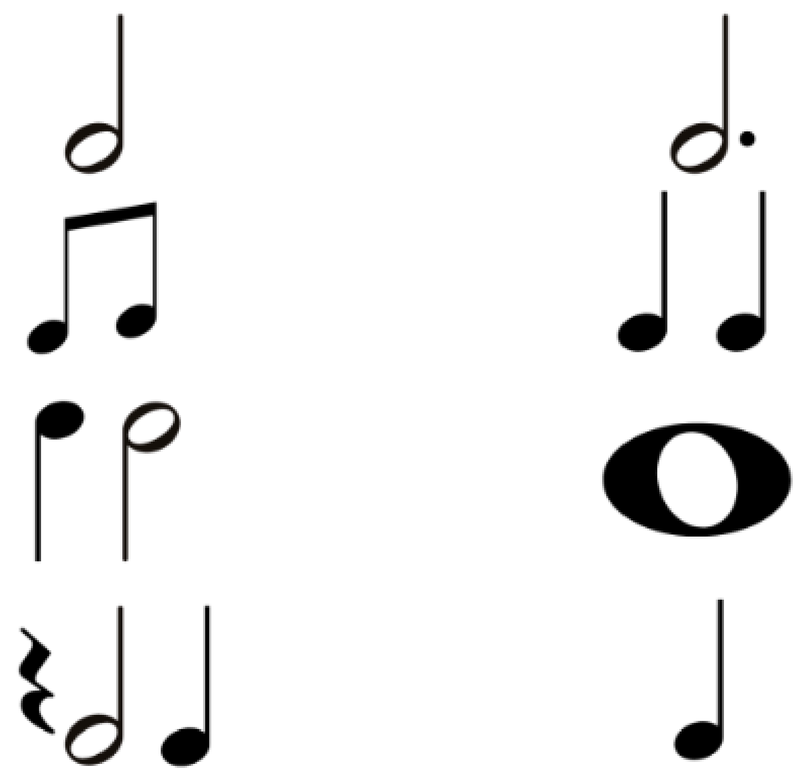

Draw lines across matching the examples with the same number of beats in each column:

9.

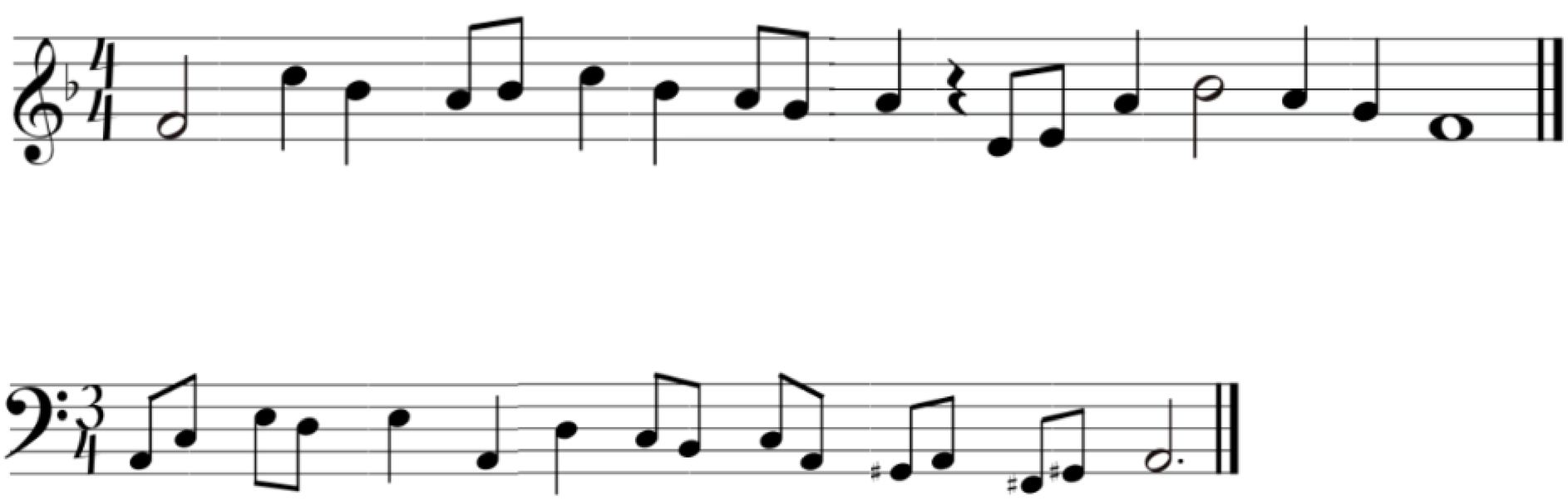

These little melodies have lost their bar-lines! Can you draw them?:

If you found this worksheet difficult so far, <u>stop here</u> and turn it in to your teacher. If it was easy, keep going as far as you can!

10.

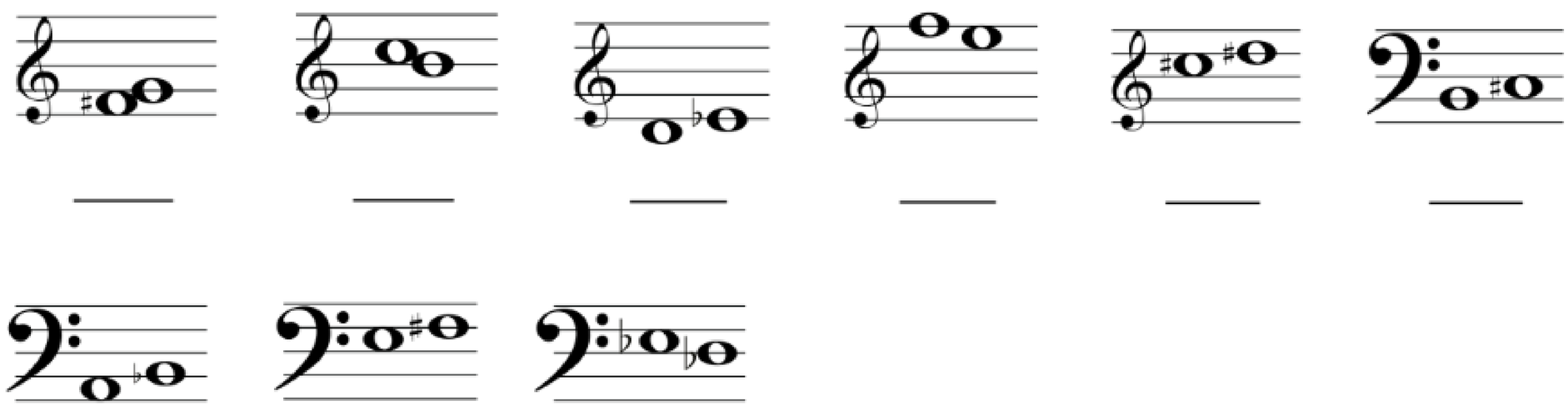

Please indicate with “W” or “H” on the lines below whether the following examples are Whole or Half steps:

11.

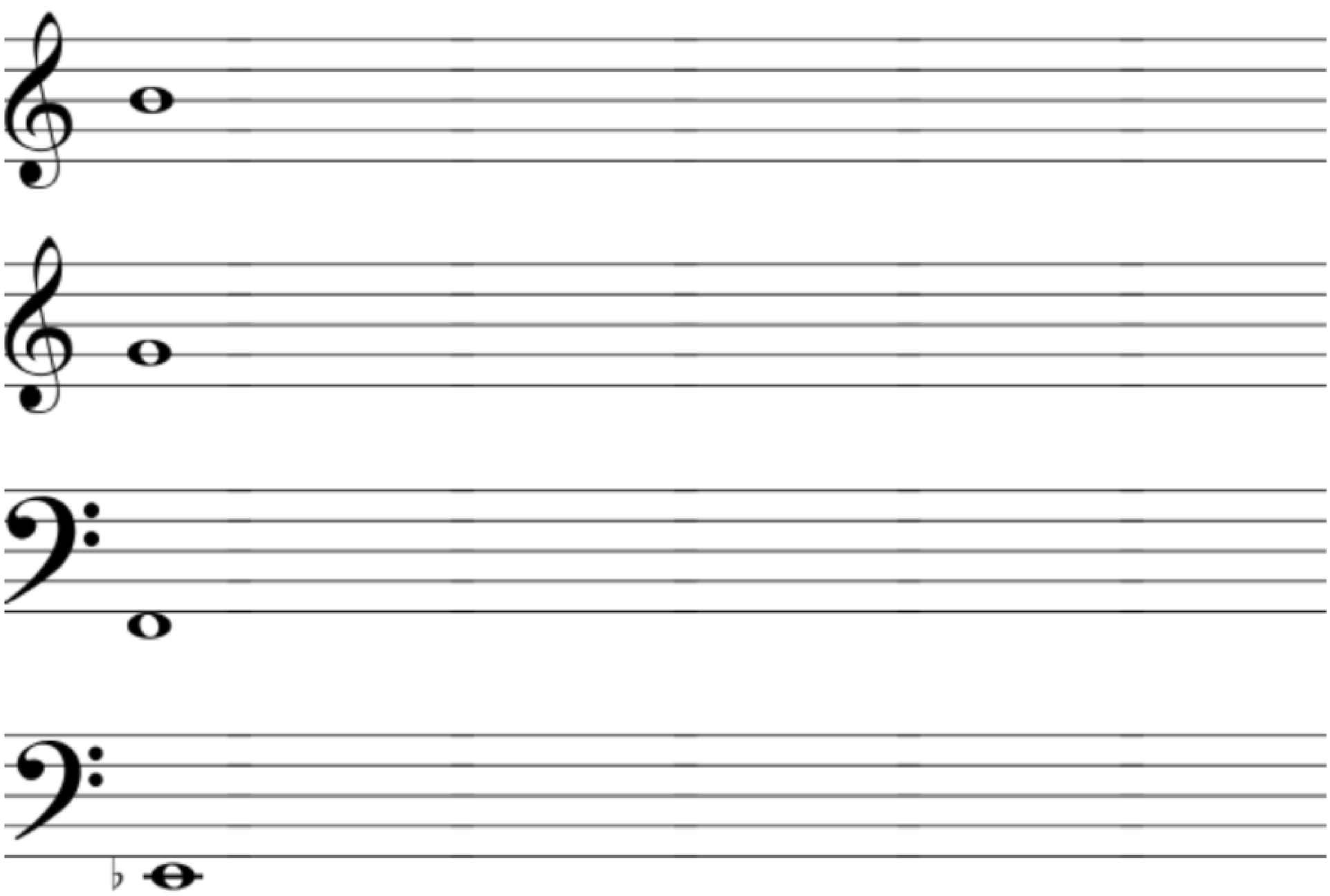

Please write a **Major Scale** starting on each of these notes, including any necessary sharps or flats, and <u>circle the half steps</u>:

12.

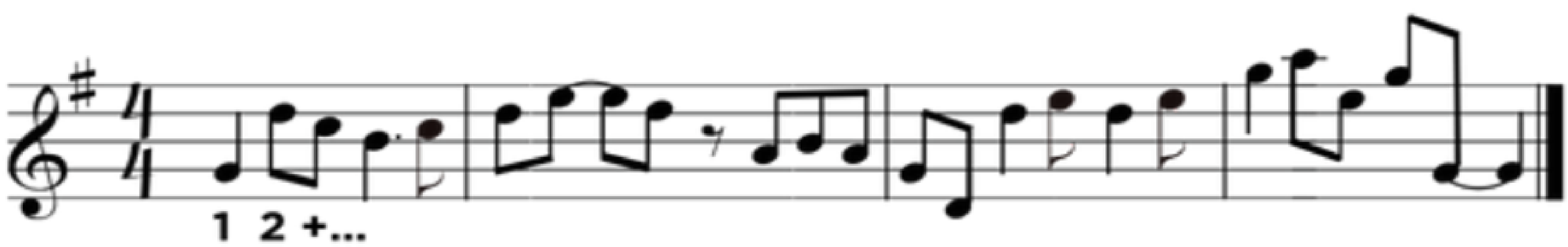

Please write in the beat numbers and “ands” (e.g. 1 + 2 +) under the corresponding notes or rests:

13.

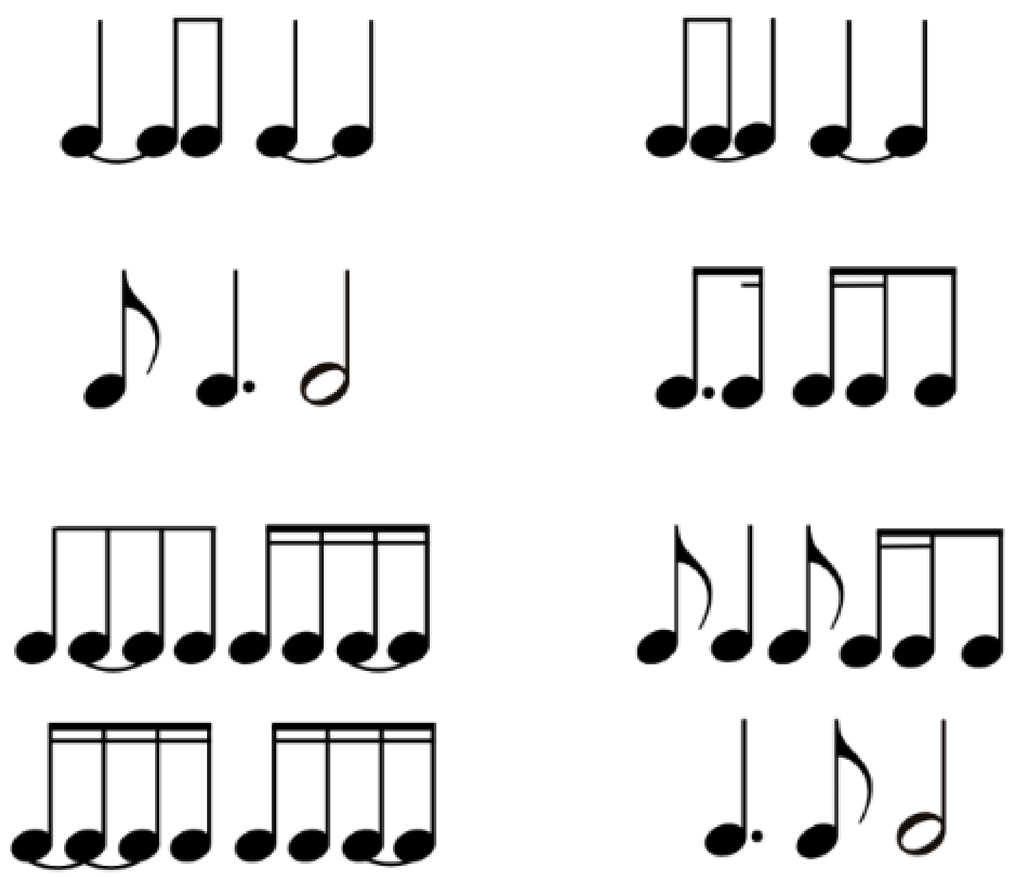

Please draw lines connecting the identical rhythms in each column:

14. Identify the major key for each key signature:

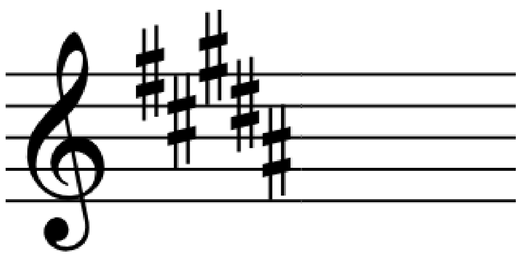

_____

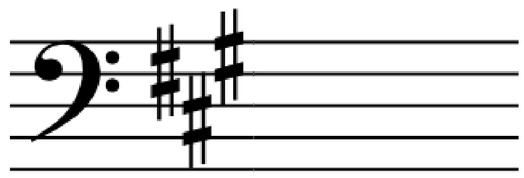

_____

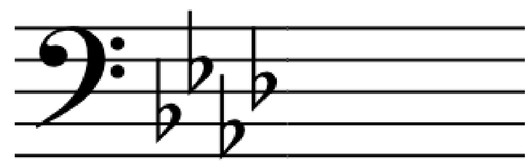

_____

15. Write the key signature for each major key:

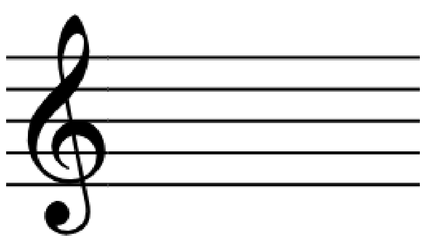

D♭ Major

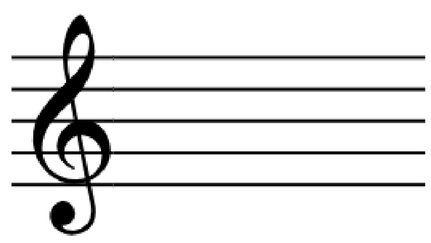

F♯ Major

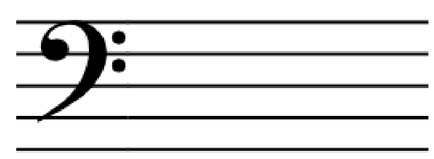

E♭ Major

16. Complete each natural, harmonic, or melodic minor scale, starting on the note given:

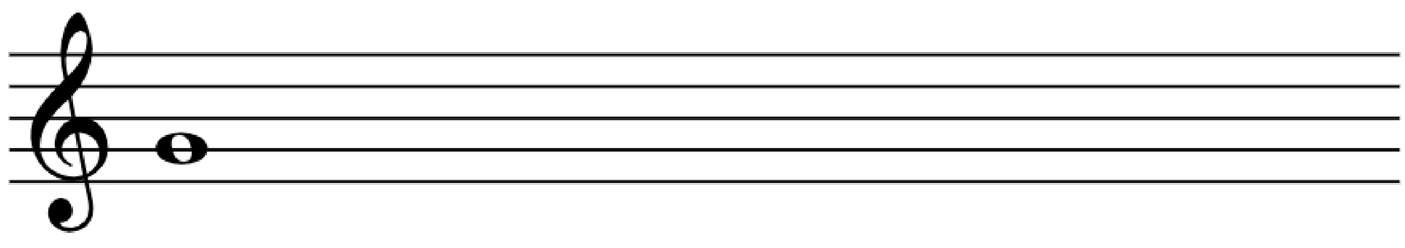

natural minor:

harmonic minor:

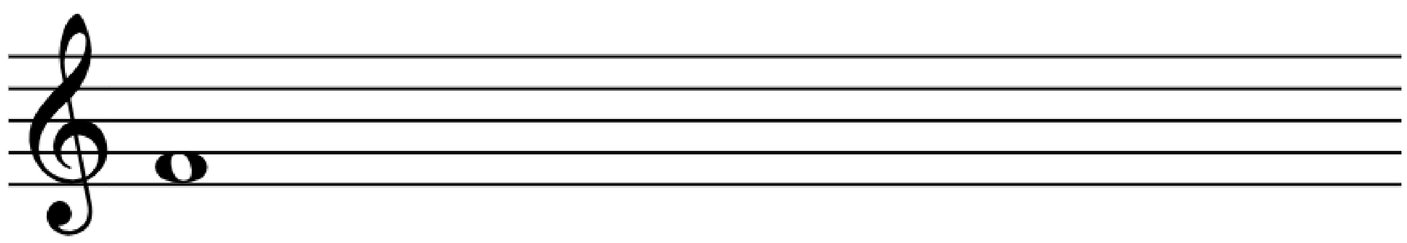

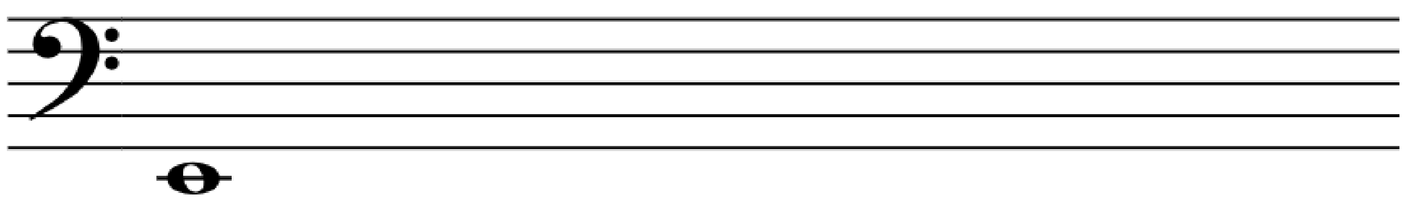

melodic minor:
(ascending and
descending)

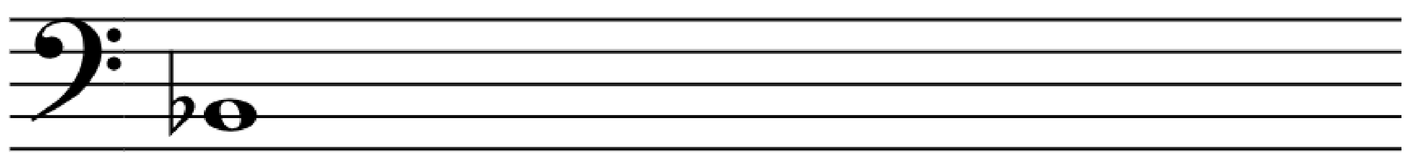

harmonic minor:

17. Identify each interval's size (2, 3, 4, etc.) and quality (Major (M), minor (m), Perfect (P), Augmented (A), or diminished (d)), e.g., m6, P4, d5, etc.:

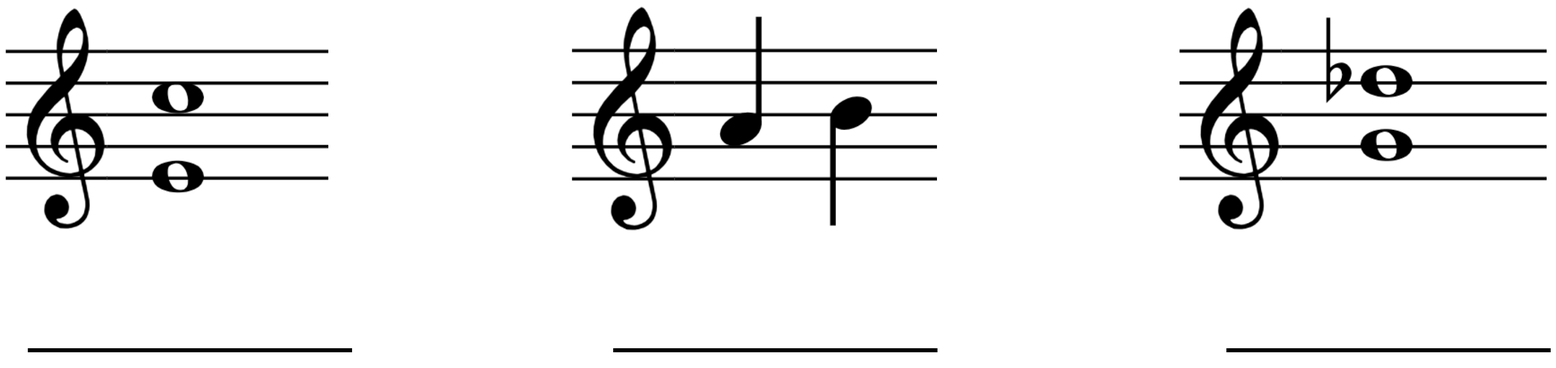

_____ _____ _____

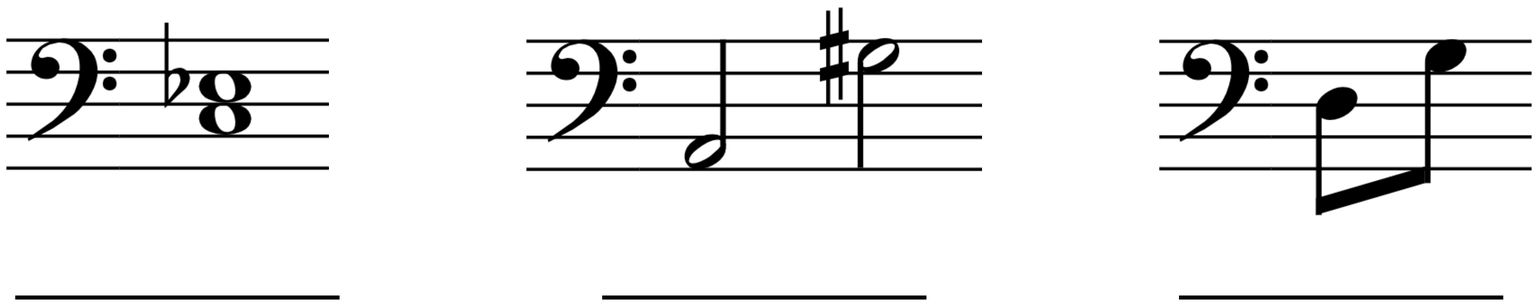

_____ _____ _____

18. Write the following intervals above or below the given note as indicated:

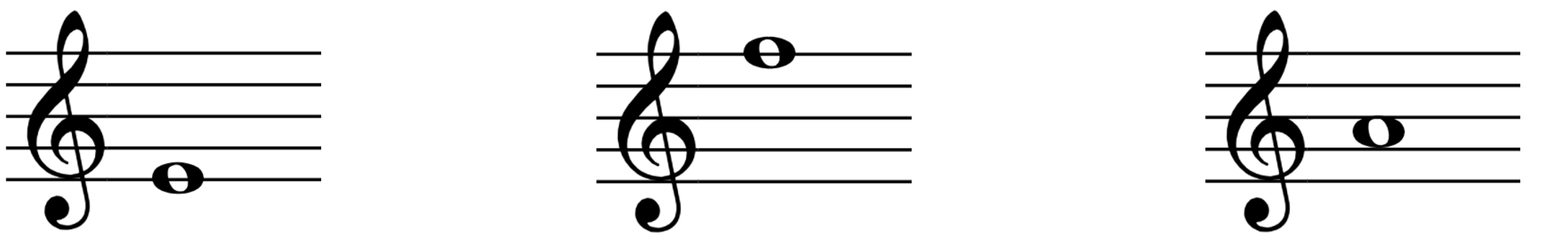

M6 above m7 below A4 above

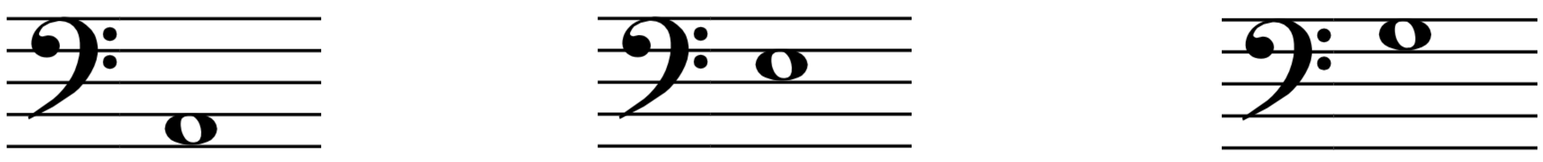

m2 above P5 below M3 below

19.

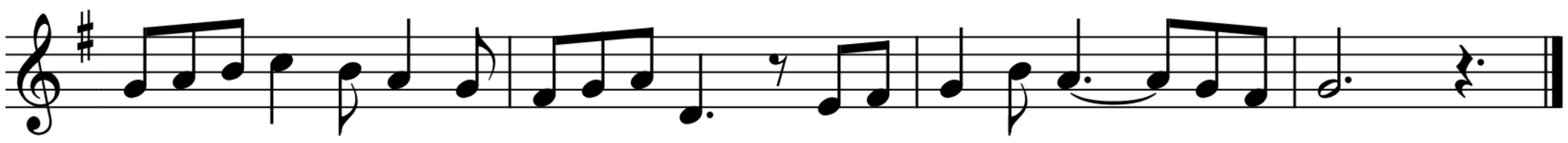

Identify the time signature of the passage below:

Your answer: _____

20.

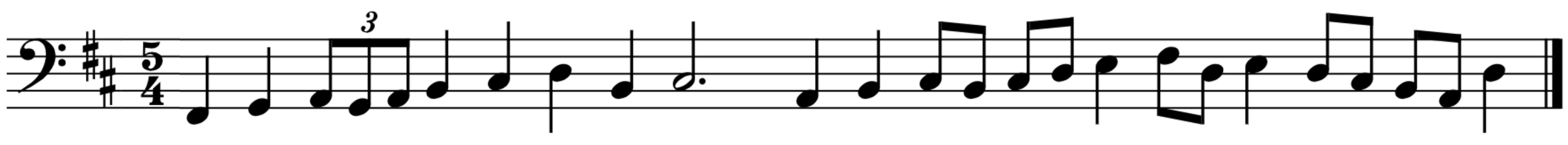

Draw in the missing barlines according to the time signature of the passage:

21.

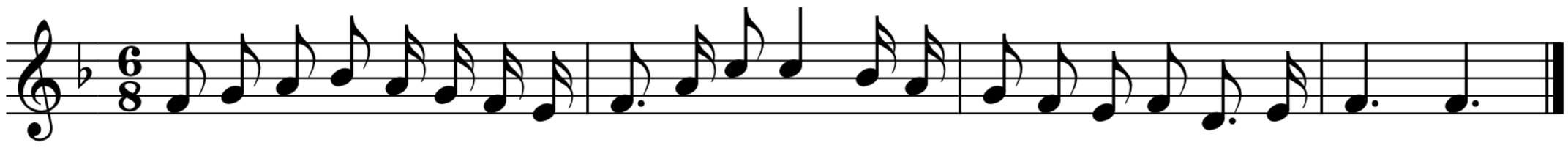

Beam the notes below according to dotted quarter beats:

22.

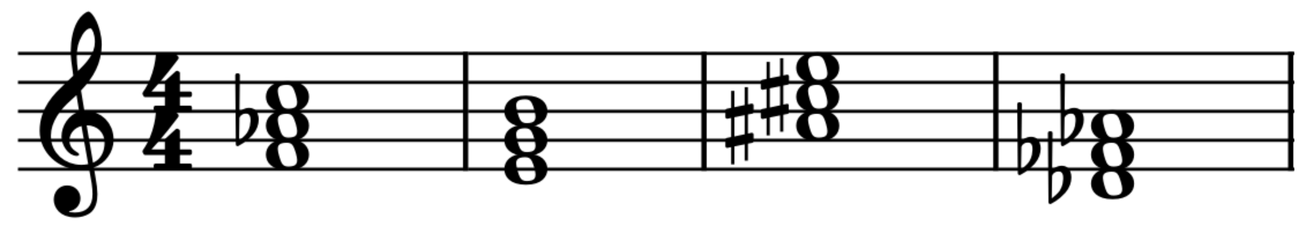

Identify the root and quality (M, m, d, A) for each of the following:

Example:

fm _____ _____ _____ _____

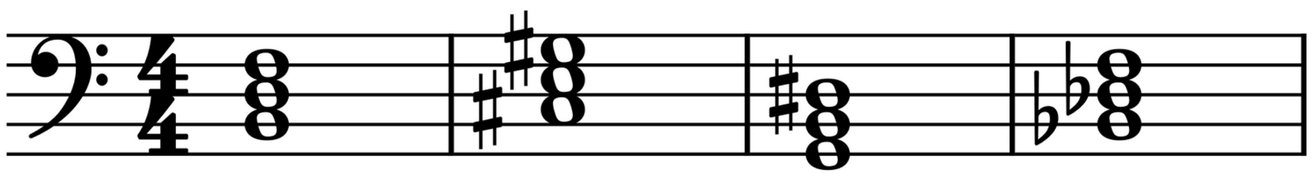

_____ _____ _____ _____

23.

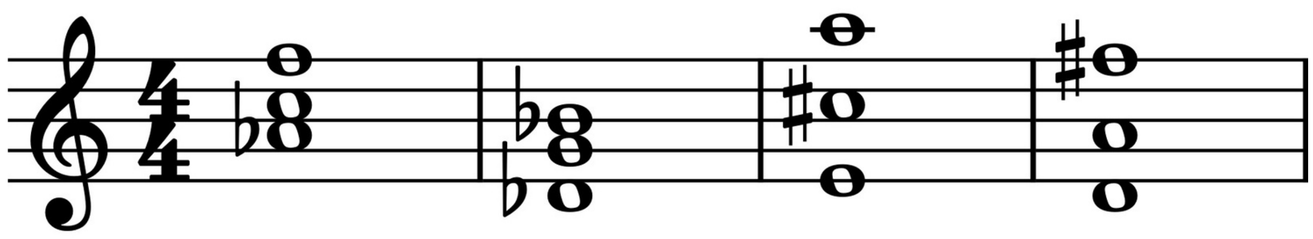

Identify the root, quality (M, m, d, A), and inversion (root position, 1st inv., or 2nd inv.) for each of the following:

Example:

fm, 1st inv. _____ _____ _____

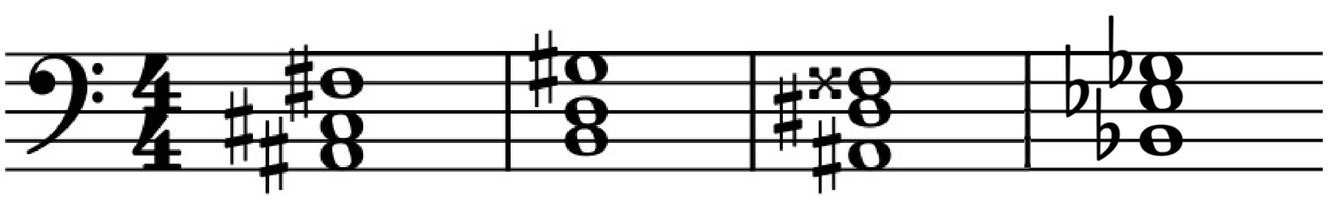

_____ _____ _____ _____

24. Label each chord below on the line beneath the staff with the correct roman numeral in G Major. Use lowercase for minor chords and uppercase for major (eg. V, ii):

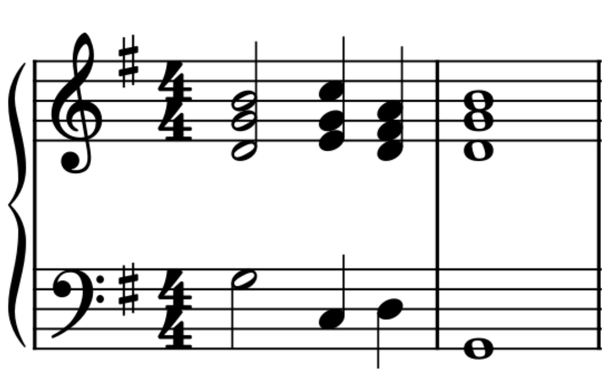

_____

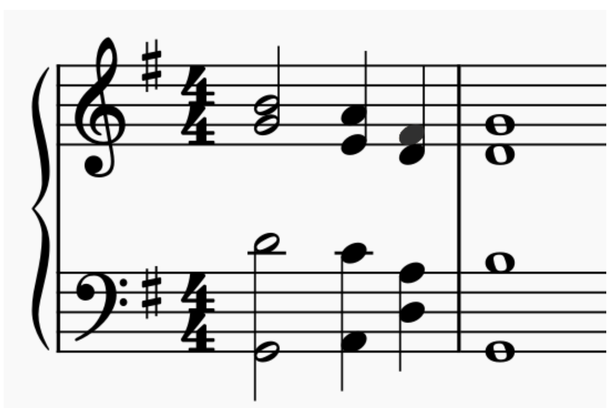

_____

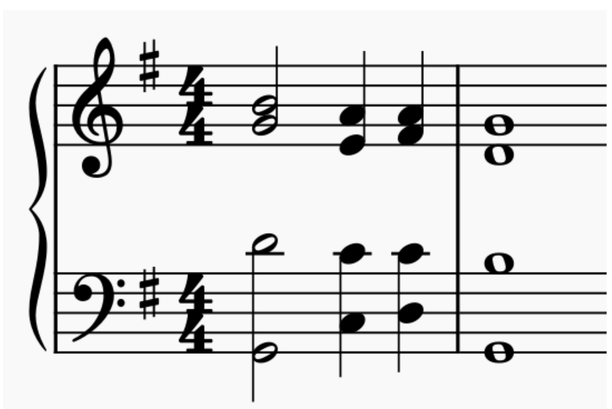

_____

24.

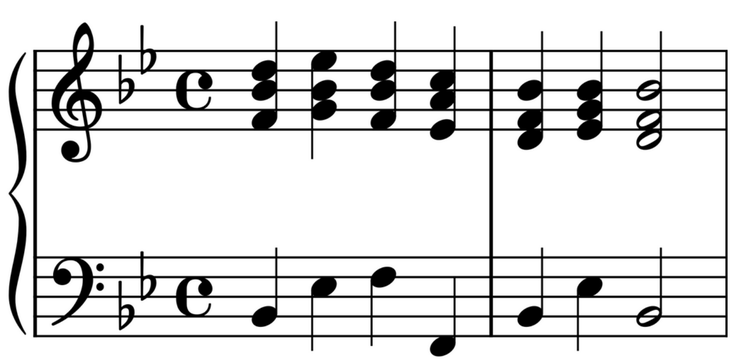

Identify the key of this exerpt and label each chord with the correct roman numeral:

Key of: ____ _____